Module 1 – Lesson 4 (Early Level)

How Many Beats?

★☆☆

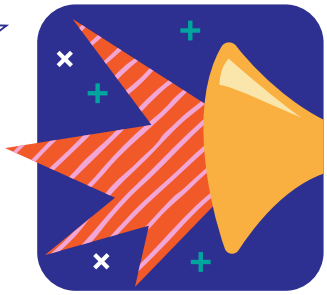

Name _____

Date _____

How many beats altogether?

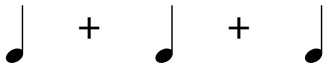

Example

1 + 1 + 1 = 3 beats

1.

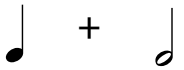

☐ + ☐ = ☐ beats

2.

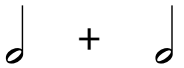

☐ + ☐ = ☐ beats

3.

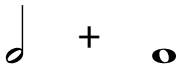

☐ + ☐ = ☐ beats

4.

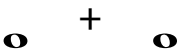

☐ + ☐ = ☐ beats

5.

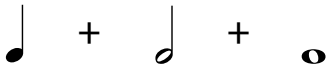

☐ + ☐ + ☐ = ☐ beats

RED ◯ AMBER ◯ GREEN ◯

Module 1 – Lesson 4 (Early Level)

How Many Beats?

★★☆

Name _____

Date _____

How many beats altogether?

1. 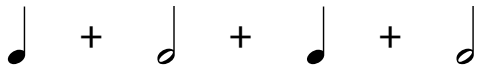

   ☐ + ☐ + ☐ + ☐ = ☐ beats

2. 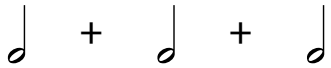

   ☐ + ☐ + ☐ = ☐ beats

3. 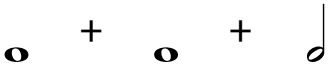

   ☐ + ☐ + ☐ = ☐ beats

4. 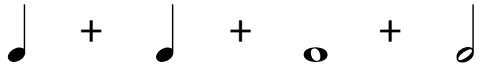

   ☐ + ☐ + ☐ + ☐ = ☐ beats

5. 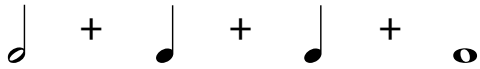

   ☐ + ☐ + ☐ + ☐ = ☐ beats

RED ◯ AMBER ◯ GREEN ◯

Module 1 – Lesson 4 (Early Level)

How Many Beats?

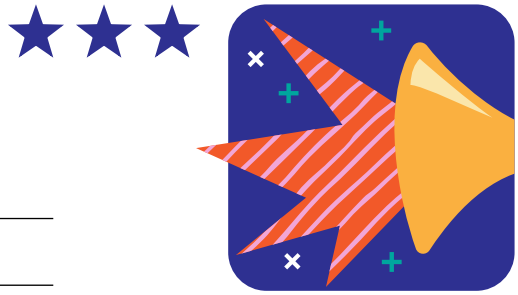

Name _____

Date _____

How many beats altogether? Be careful, some of these are addition and some are subtraction!

1. 𝅝 + 𝅗𝅥

☐ + ☐ = ☐ beats

2. 𝅝 - 𝅗𝅥

☐ - ☐ = ☐ beats

3. 𝅝 - 𝅗𝅥

☐ - ☐ = ☐ beats

4. 𝅗𝅥 + 𝅗𝅥 + 𝅗𝅥

☐ + ☐ + ☐ = ☐ beats

5. 𝅗𝅥 - 𝅗𝅥

☐ - ☐ = ☐ beats

RED ◯ AMBER ◯ GREEN ◯

Module 1 – Lesson 4 (First Level Basic)

How Many Beats?

★☆☆

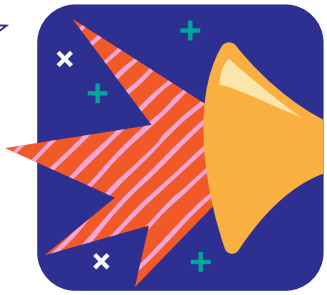

Name _____

Date _____

How many beats altogether?

Example

𝅗𝅥 + 𝅘𝅥 + 𝅘𝅥𝅮

2 + 1 + ½ = 3½ beats

1. 𝅗𝅥 + 𝅗𝅥

☐ + ☐ = ☐ beats

2. 𝅘𝅥 + 𝅘𝅥 + 𝅘𝅥𝅮

☐ + ☐ + ☐ = ☐ beats

3. 𝅝 + 𝅗𝅥 + 𝅘𝅥𝅮

☐ + ☐ + ☐ = ☐ beats

4. 𝅘𝅥𝅮 + 𝅘𝅥𝅮

☐ + ☐ = ☐ beats

5. 𝅘𝅥 + 𝅘𝅥𝅮 + 𝅘𝅥𝅮

☐ + ☐ + ☐ = ☐ beats

RED ◯ AMBER ◯ GREEN ◯

Module 1 – Lesson 4 (First Level Basic)

How Many Beats?

★☆☆

Name _____

Date _____

How many beats altogether? Be careful, some of these are addition and some are subtraction!

1. 𝅗𝅥 + 𝅗𝅥 + 𝅘𝅥

☐ + ☐ + ☐ = ☐ beats

2. 𝅗𝅥 + 𝅗𝅥 - 𝅘𝅥

☐ + ☐ - ☐ = ☐ beats

3. 𝅗𝅥 + 𝅘𝅥𝅮 + 𝅘𝅥𝅮

☐ + ☐ + ☐ = ☐ beats

4. 𝅗𝅥 + 𝅘𝅥𝅮 - 𝅘𝅥𝅮

☐ + ☐ - ☐ = ☐ beats

5. 𝅝 + 𝅝 + 𝅝

☐ + ☐ + ☐ = ☐ beats

6. 𝅝 + 𝅘𝅥𝅮 - 𝅝

☐ + ☐ - ☐ = ☐ beats

RED ◯ AMBER ◯ GREEN ◯

Module 1 – Lesson 4 (First Level Basic)

How Many Beats?

★★☆

Name _____

Date _____

How many beats altogether?

1. ♪ + ♪ + ♫

☐ + ☐ + ☐ = ☐ beats

2. ♪ + ♪ - ♪

☐ + ☐ - ☐ = ☐ beats

3. ♫ - ♪

☐ - ☐ = ☐ beats

4. 𝅝 + 𝅗𝅥 + ♫

☐ + ☐ + ☐ = ☐ beats

5. 𝅝 + 𝅗𝅥 - ♫

☐ + ☐ - ☐ = ☐ beats

RED ◯ AMBER ◯ GREEN ◯

Missing Notes

★☆☆

Name _____

Date _____

Can you work out which notes are missing?

1. 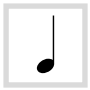 + ☐ = **2** beats

2. 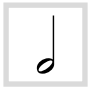 + ☐ = **4** beats

3. 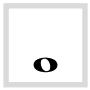 + ☐ = **5** beats

4. 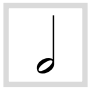 + ☐ = **6** beats

5. 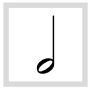 + ☐ = **3** beats

RED ◯ AMBER ◯ GREEN ◯

The Brassketeers © Scottish Opera

Module 1 – Lesson 4 (First Level Basic)

Colour By Code

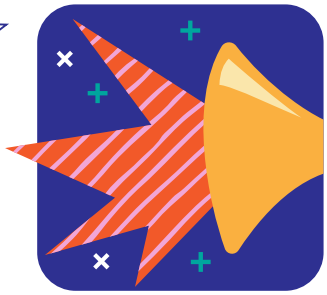

Name _____

Date _____

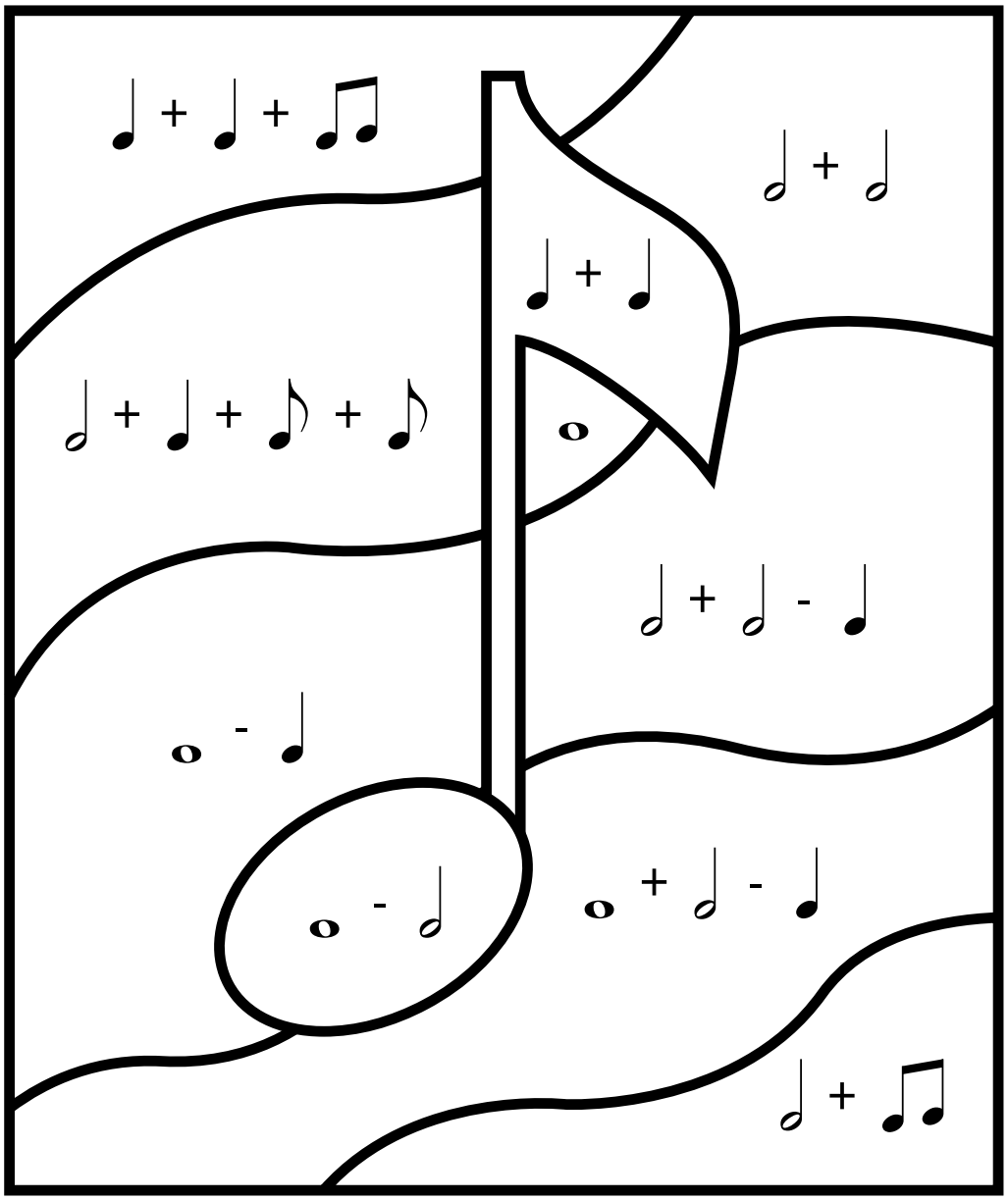

Colour the image below using this code:

2 beats = blue **3 beats** = red **4 beats** = pink **5 beats** = purple

RED AMBER GREEN

Missing Notes

★☆☆

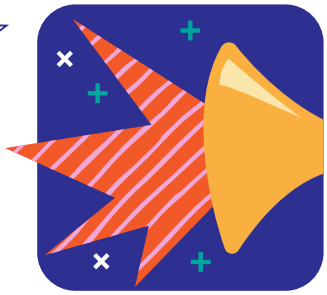

Name _____

Date _____

Can you put the missing notes back into these bars?

Remember, there must be **4 beats** in each bar.

1.

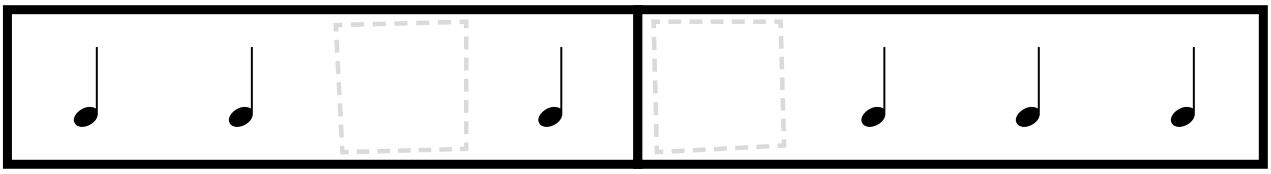

2.

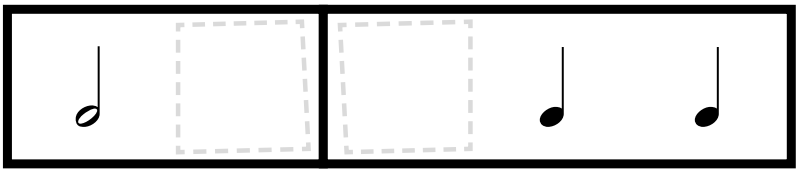

3.

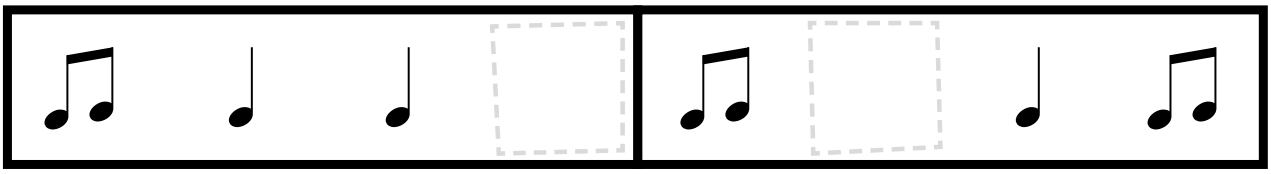

4.

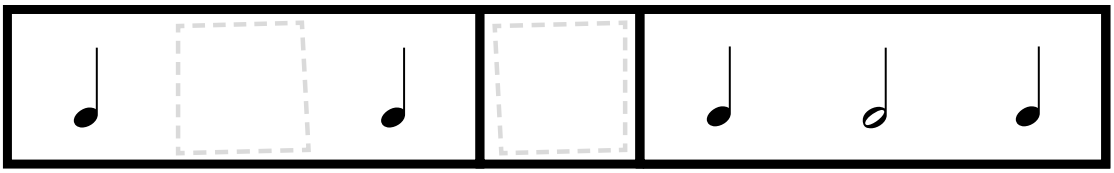

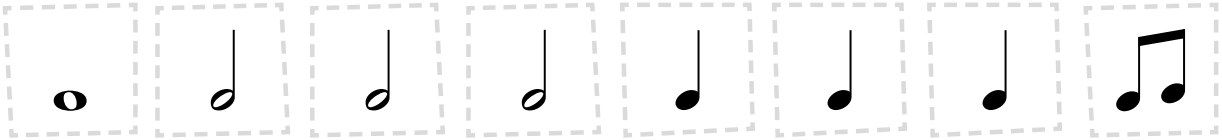

RED ◯ AMBER ◯ GREEN ◯

Missing Notes

★★☆

Name _____

Date _____

Draw the missing notes in these bars of music.

Remember, there must be **4 beats** in each bar.

1.

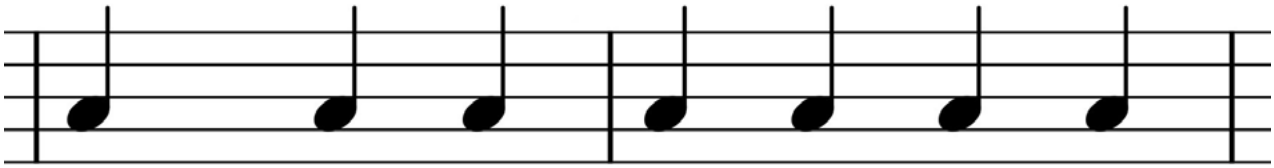

2.

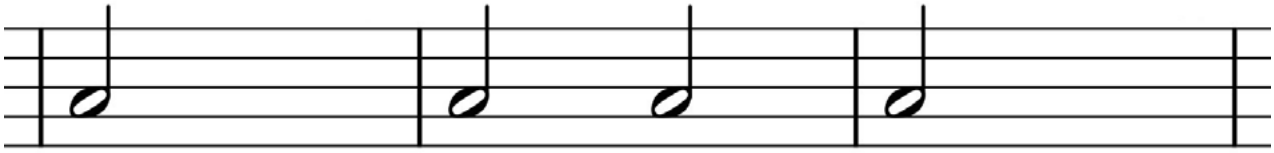

3.

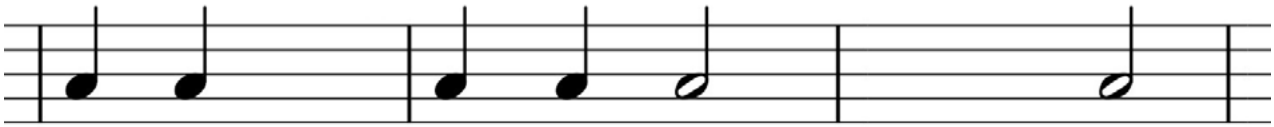

4.

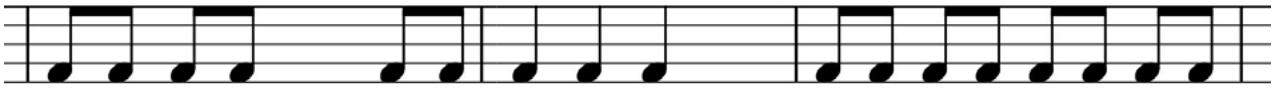

5.

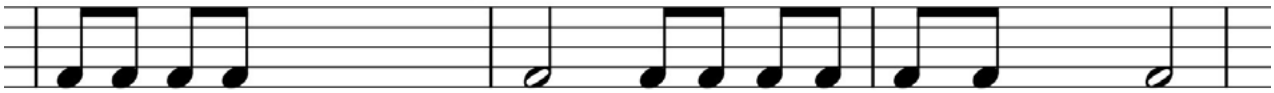

RED AMBER GREEN

Divide The Bars

★☆☆

Name _____

Date _____

Can you divide these notes into bars?

Remember, there must be **4 beats** in each bar.

Example

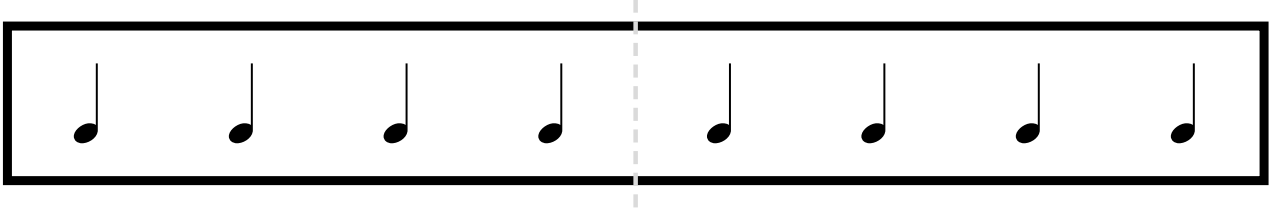

1.

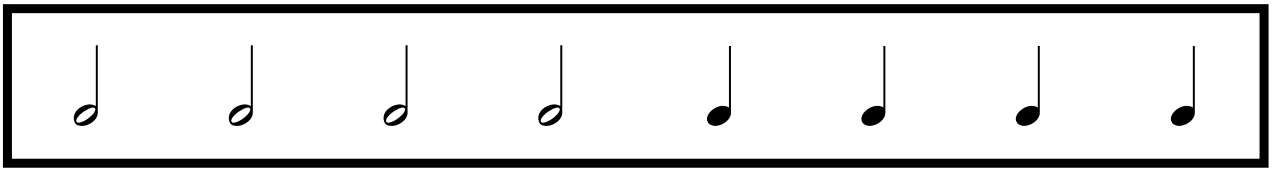

2.

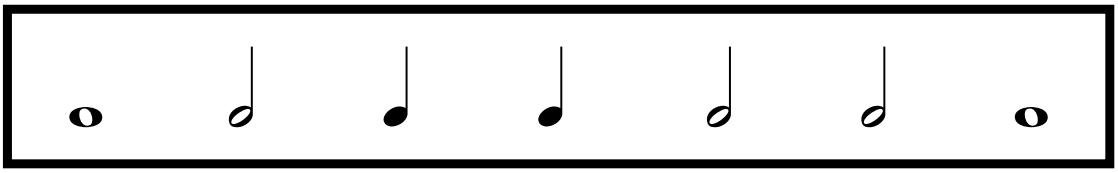

3.

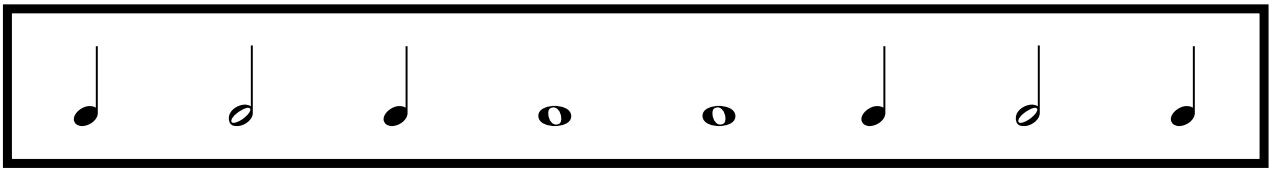

RED AMBER GREEN

Missing Bar Lines

★☆☆

Name _____

Date _____

Can you divide these notes into bars?

Remember, there must be **4 beats** in each bar.

1.

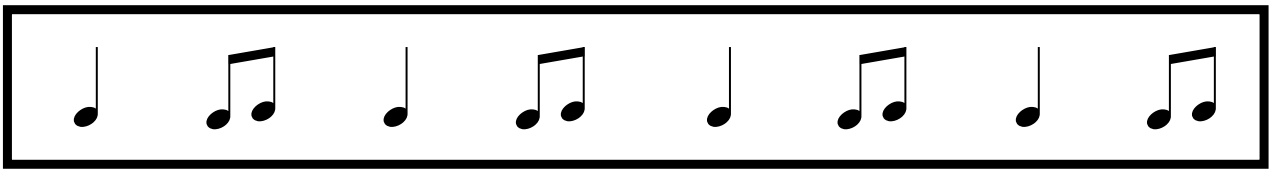

2.

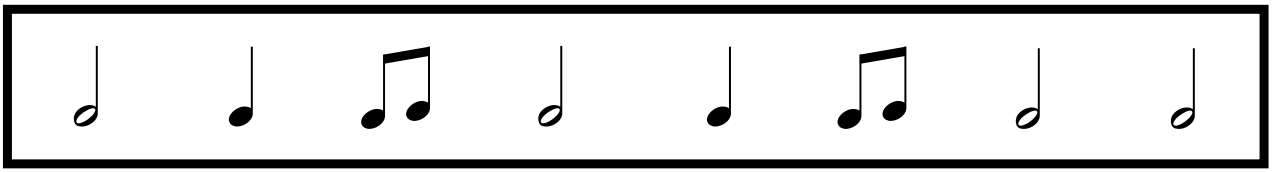

3.

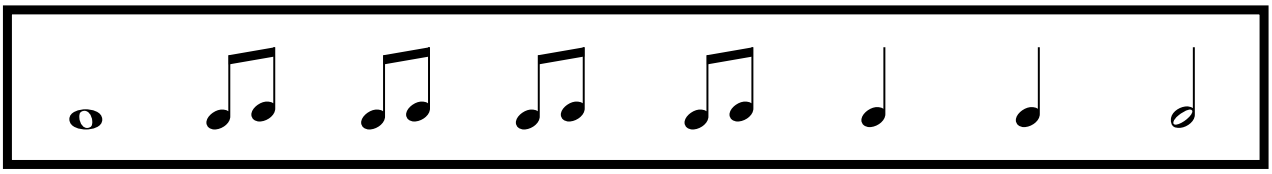

4.

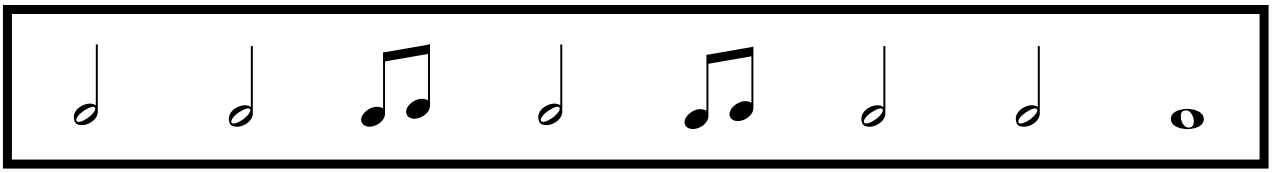

RED AMBER GREEN

Missing Bar Lines

★★☆

Name _____

Date _____

Can you put the missing bar lines into these bars of music?

Remember, there must be **4 beats** in each bar.

Example

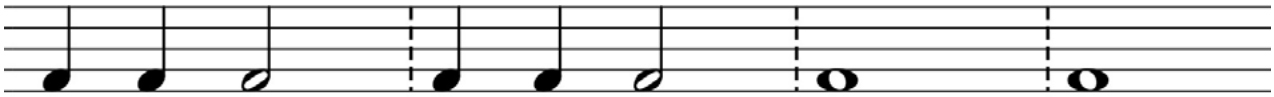

1.

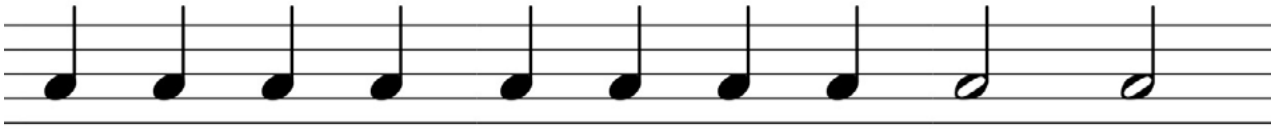

2.

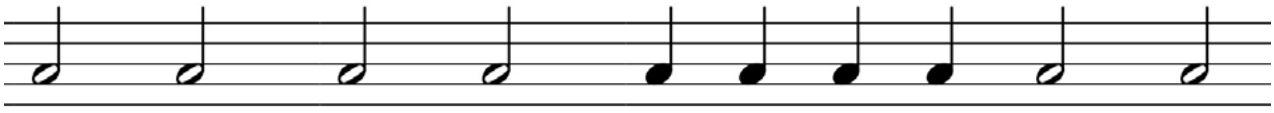

3.

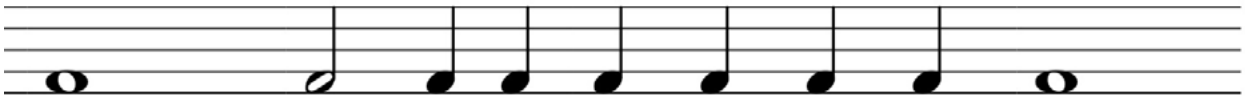

4.

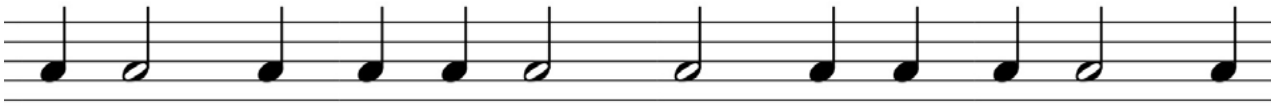

RED ◯ AMBER ◯ GREEN ◯

Module 1 – Lesson 4 (First Level Ext.)

Missing Bar Lines

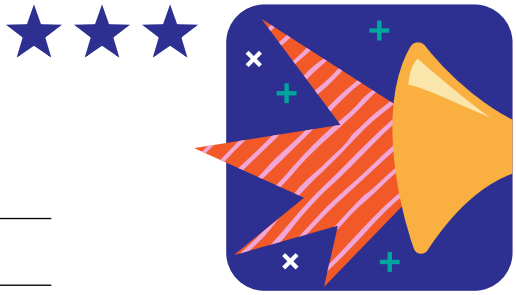

Name _____

Date _____

Can you put the missing bar lines into these bars of music?

Remember, there must be **4 beats** in each bar.

1.

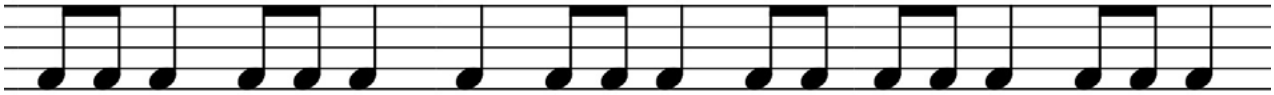

2.

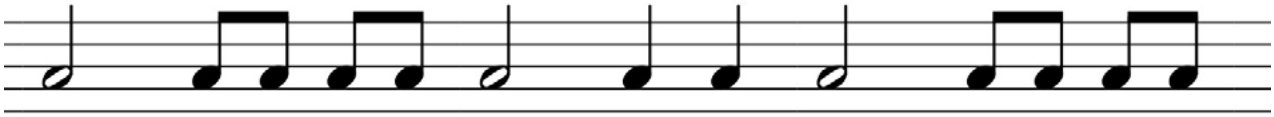

3.

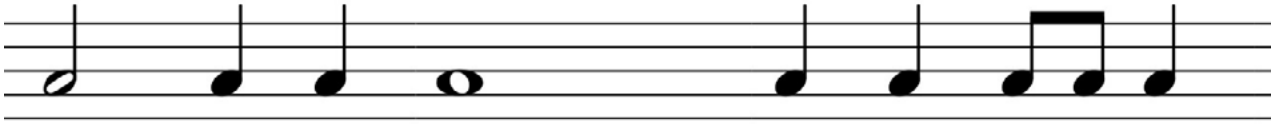

4.

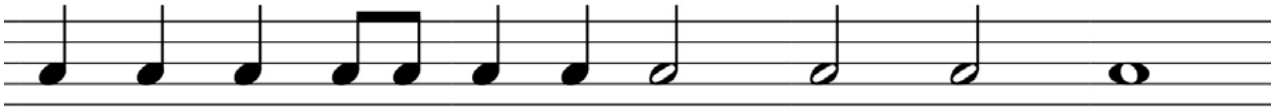

5.

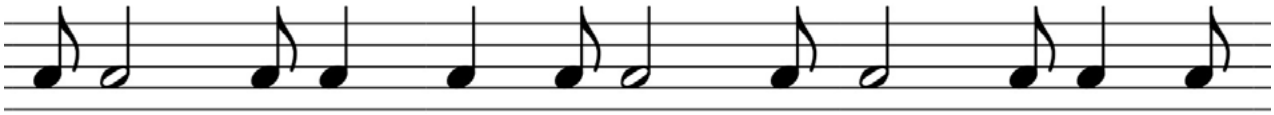

6.

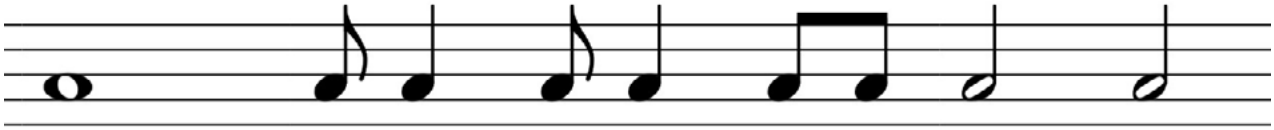

RED AMBER GREEN